Name_____Date_____

1.NBT.B.2 Understand that the two digits of a two-digit number represent amounts of tens and ones.

1.

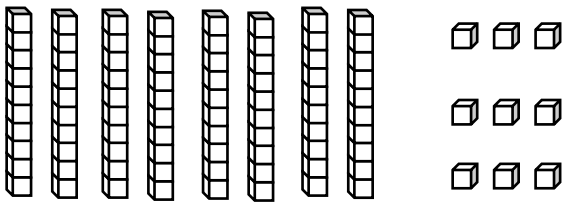

Circle the base ten blocks that show the number 42 .

2.

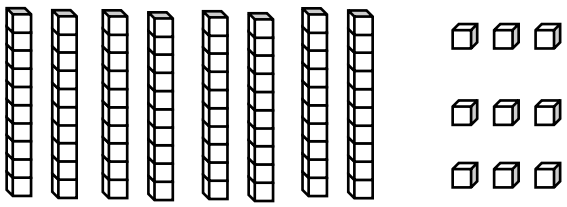

Circle the base ten blocks that show the number 65 .

3.

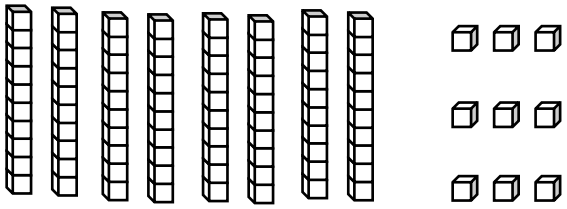

Circle the base ten blocks that show the number 38 .

4.

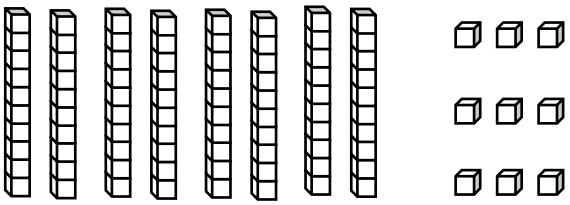

Circle the base ten blocks that show the number 76 .

Write the numeral that each quantity represents.

5. _____

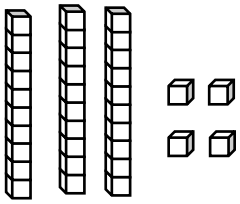

6. _____

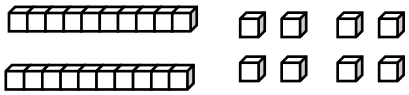

7. _____

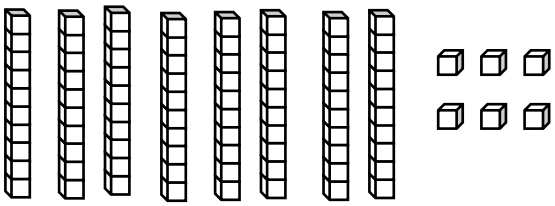

8. _____

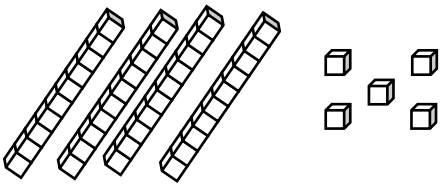

9. Maria has 27 marbles in her marble bag.
Which picture shows how many marbles she has?
Explain how you know.

a.

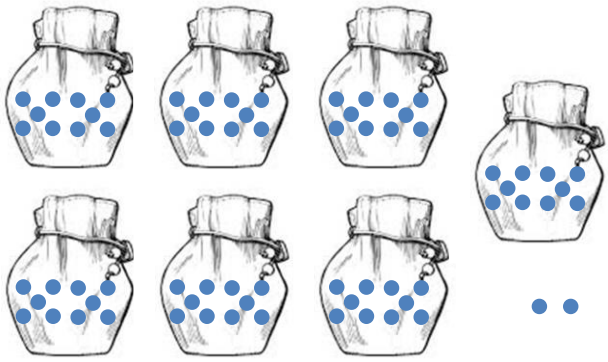

b.

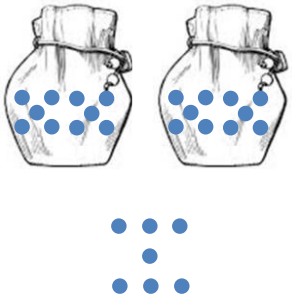