Name_____Date_____

K.G.2 – Correctly name shapes regardless of their orientations or overall size.

Naming Shapes Assessment

Write the names of the shapes on the lines.

1. 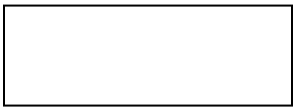 _____	2. 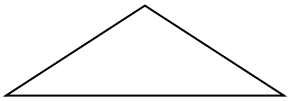 _____	3. 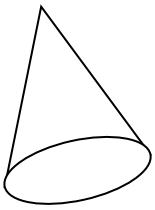 _____
4. 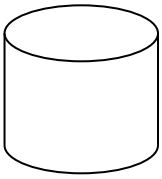 _____	5. 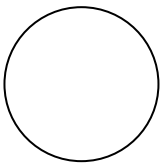 _____	6. 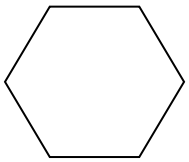 _____
7. 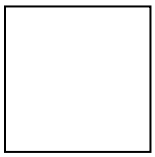 _____	8. 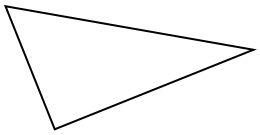 _____	9. 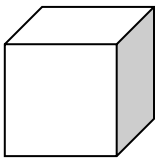 _____