Name_____Date_____

More and Less to 10

Count the objects in the middle box. Draw a set that has more and a set that has less. Write the numbers for each set.

For example:

Less		More
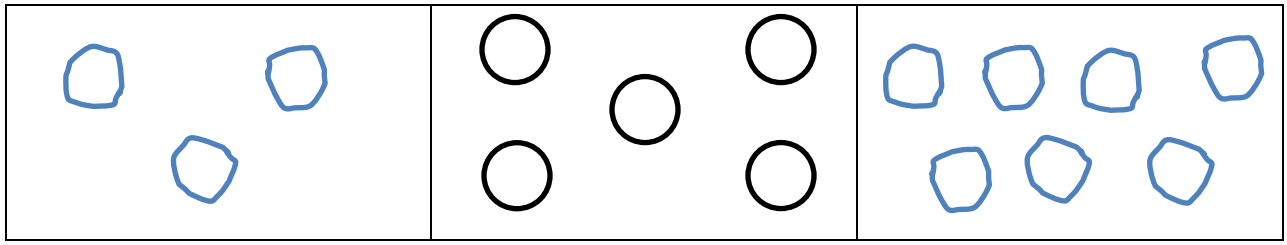		
3	5	7

Less		More
	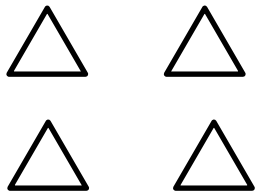	

Less		More
	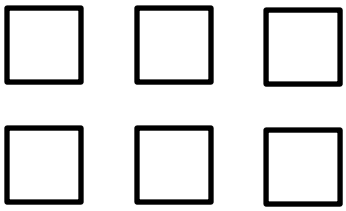	

Less **More**

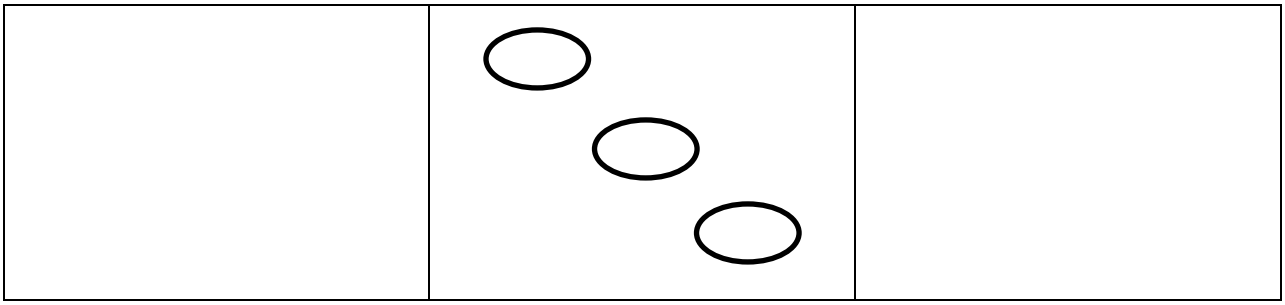

Less **More**

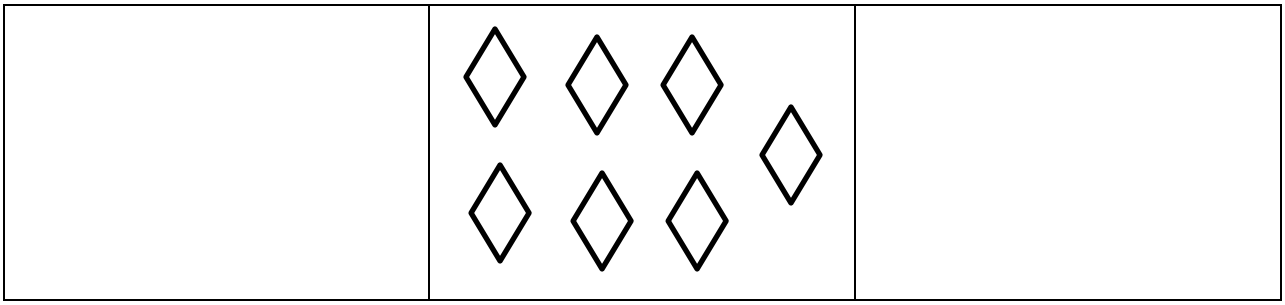

Less **More**

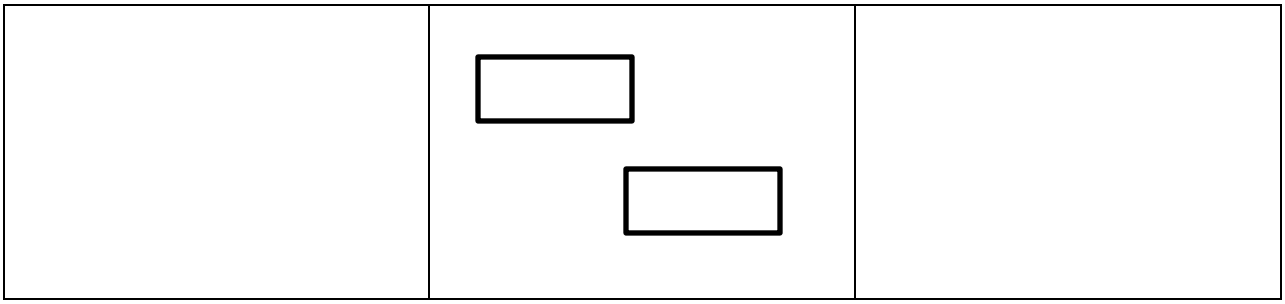