Geometry – Unit 1 Practice
Recognizing Building Blocks
G.CO.A.1

Name: _____!

Date: _____ Pd: ____

What Is This?	Line	Segment	Ray
1) 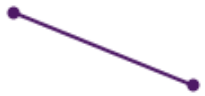			
2) 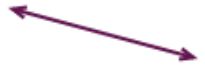			
3) 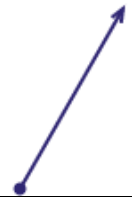			
Name the Following Figures:	**With Symbols**	**With Words**	**Alternate Ways?**
4) 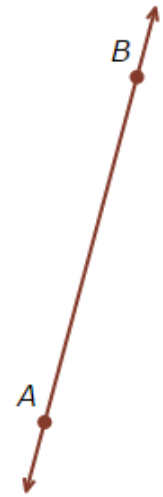			
5) 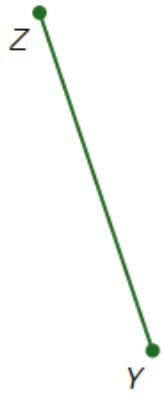			
6) 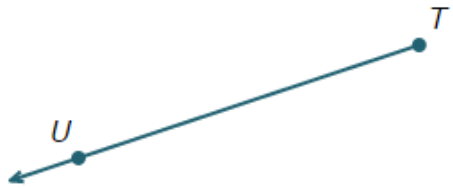			